Cambridge International Examinations
Cambridge International General Certificate of Secondary Education

COMBINED SCIENCE **0653/11**

Paper 1 Multiple Choice **October/November 2014**

45 minutes

Additional Materials: Multiple Choice Answer Sheet
Soft clean eraser
Soft pencil (type B or HB is recommended)

READ THESE INSTRUCTIONS FIRST

Write in soft pencil.
Do not use staples, paper clips, glue or correction fluid.
Write your name, Centre number and candidate number on the Answer Sheet in the spaces provided unless this has been done for you.
DO **NOT** WRITE IN ANY BARCODES.

There are **forty** questions on this paper. Answer **all** questions. For each question there are four possible answers **A**, **B**, **C** and **D**.
Choose the **one** you consider correct and record your choice in **soft pencil** on the separate Answer Sheet.

Read the instructions on the Answer Sheet very carefully.

Each correct answer will score one mark. A mark will not be deducted for a wrong answer.
Any rough working should be done in this booklet.
A copy of the Periodic Table is printed on page 20.
Electronic calculators may be used.

This document consists of **17** printed pages and **3** blank pages.

© UCLES 2014

https://xtremepape.rs/

1 Which characteristics help to define a living organism?

A diffusion, movement, respiration

B excretion, nutrition, sensitivity

C excretion, reproduction, transpiration

D growth, inspiration, nutrition

2

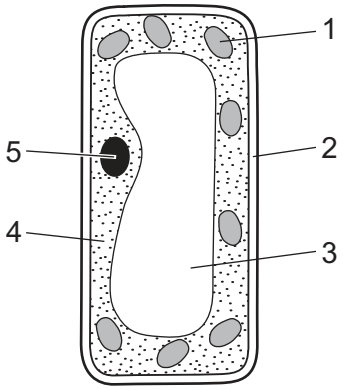

The diagram shows a plant cell.

Which two parts are found in plant cells but **not** in animal cells?

A 1 and 5 **B** 2 and 3 **C** 2 and 4 **D** 3 and 5

3 The table shows the concentration (in parts per million) of three ions inside and outside a plant cell.

	inside cell	outside cell
magnesium ions	38	50
nitrate ions	825	700
sulfate ions	145	200

In which directions would the ions diffuse?

	magnesium ions	nitrate ions	sulfate ions
A	+	+	+
B	+	–	+
C	–	+	–
D	–	–	–

key
+ = diffuses into cell
– = diffuses out of cell

https://xtremepape.rs/

4

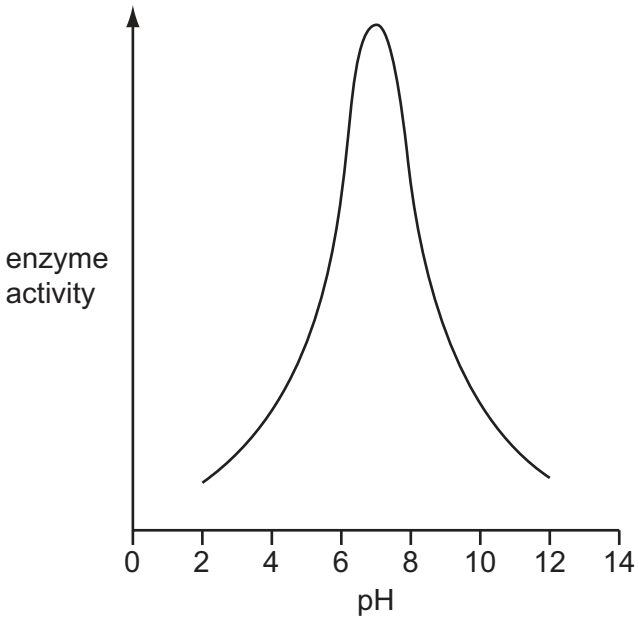

An experiment is carried out to investigate the effect of pH on the activity of an enzyme.

The graph shows the results.

At which pH is this enzyme most active?

A 2 **B** 5 **C** 7 **D** 12

5 Which two nutrients are needed for the development of strong bones and teeth?

A vitamin C and calcium

B vitamin C and iron

C vitamin D and calcium

D vitamin D and iron

https://xtremepape.rs/

6

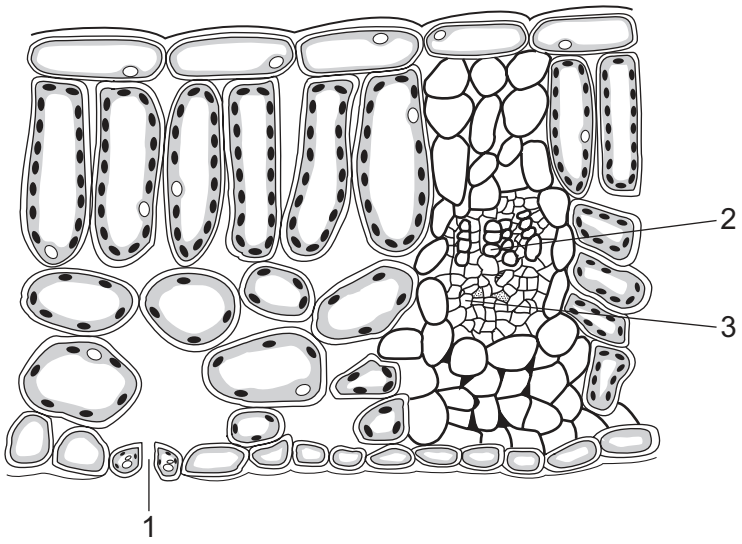

The diagram shows a section through a leaf.

Which part brings water to the leaf and through which part does water leave?

	brings water	water leaves
A	1	2
B	1	3
C	2	1
D	3	1

7 Which row describes the movement of a substance in a plant transport tissue?

	tissue	substance	direction of movement
A	phloem	sugar	down only
B	phloem	sugar	up and down
C	xylem	water	up and down
D	xylem	water and mineral ions	down only

https://xtremepape.rs/

8 Four students assembled apparatus intended to show that air breathed out contains more carbon dioxide than air breathed in.

Which apparatus is assembled correctly?

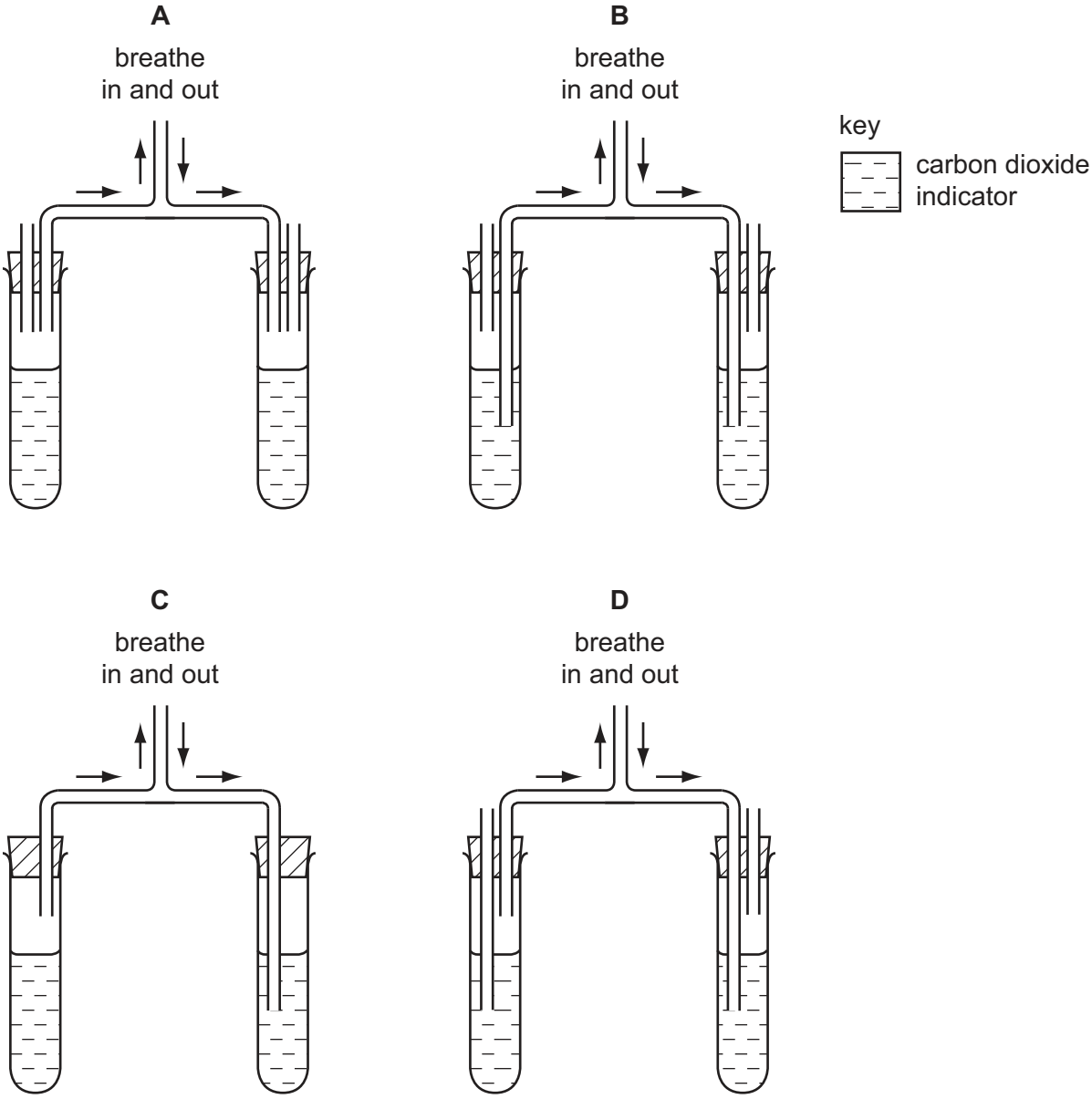

9 Which gives these structures in order of their increasing diameter?

A bronchi → bronchioles → trachea

B bronchi → trachea → bronchioles

C bronchioles → bronchi → trachea

D trachea → bronchi → bronchioles

https://xtremepape.rs/

10 When a food is heated with Benedict's solution, an orange colour appears.

Which nutrient must be present in the food?

A fat

B protein

C reducing sugar

D starch

11

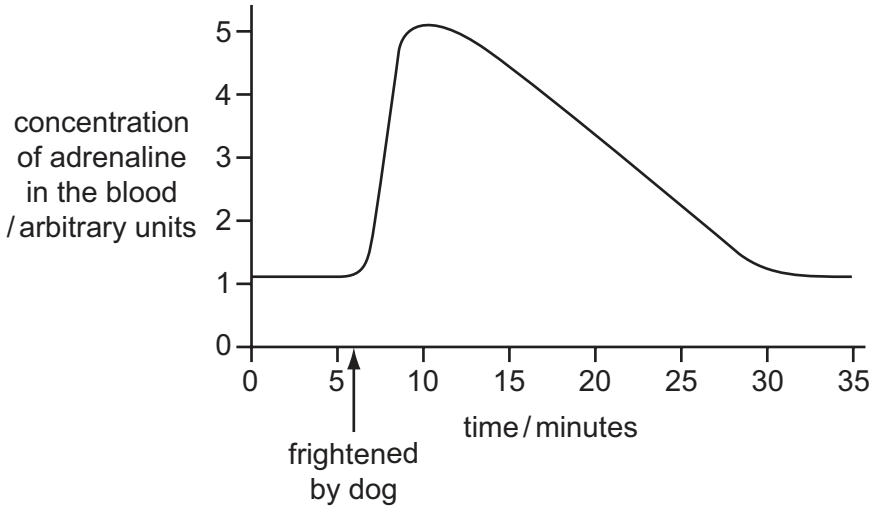

A student is frightened by a dog and runs away.

The changes in the concentration of adrenaline in the student's blood are shown in the graph.

What explains the gradual fall in the adrenaline concentration after the fright?

A It is destroyed by the liver.

B It is reabsorbed by the glands that produced it.

C It is respired to release energy.

D It is used up by the contracting muscles.

12 Where does a fertilised human egg normally become implanted?

A ovary

B oviduct

C uterus

D vagina

https://xtremepape.rs/

13 The diagram shows a food chain.

maize → mouse → owl

Which terms correctly describe the organisms in this food chain?

	maize	mouse	owl
A	consumer	carnivore	producer
B	consumer	herbivore	carnivore
C	producer	carnivore	herbivore
D	producer	herbivore	carnivore

14 Two liquids are separated by fractional distillation.

This is possible because the liquids differ in their

A boiling points.

B colour.

C density.

D solubility in water.

15 The fertiliser ammonium sulfate has the formula $(NH_4)_2SO_4$.

How many atoms of each element are present?

	number of hydrogen atoms	number of nitrogen atoms	number of oxygen atoms	number of sulfur atoms
A	4	1	1	1
B	4	2	4	1
C	8	1	4	1
D	8	2	4	1

https://xtremepape.rs/

16

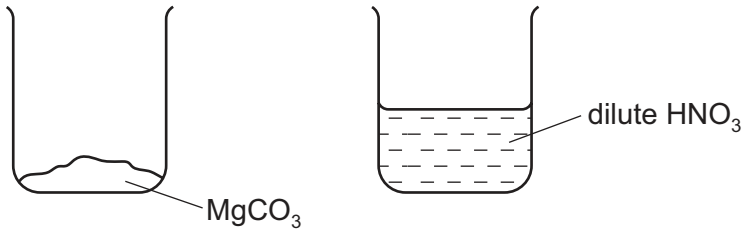

The contents of the two beakers shown are mixed.

Which salt is formed?

A magnesium nitrate

B magnesium sulfate

C manganese nitrate

D manganese sulfate

17 A sweet potato is cut into pieces and cooked.

In which pan does the potato cook most quickly?

A

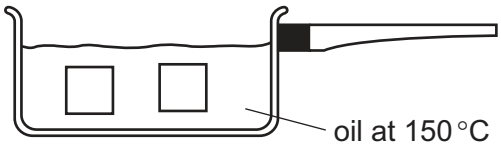

B

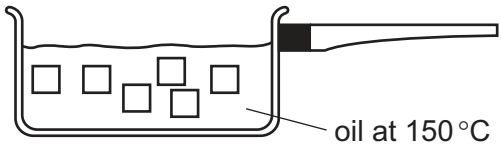

C

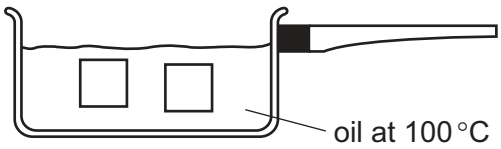

D

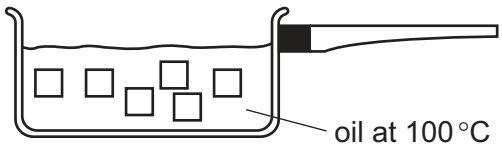

18 Element X forms a basic oxide.

Which row describes element X and its position in the Periodic Table?

	type of element	position in the Periodic Table
A	metal	on the left
B	metal	on the right
C	non-metal	on the left
D	non-metal	on the right

https://xtremepape.rs/

19

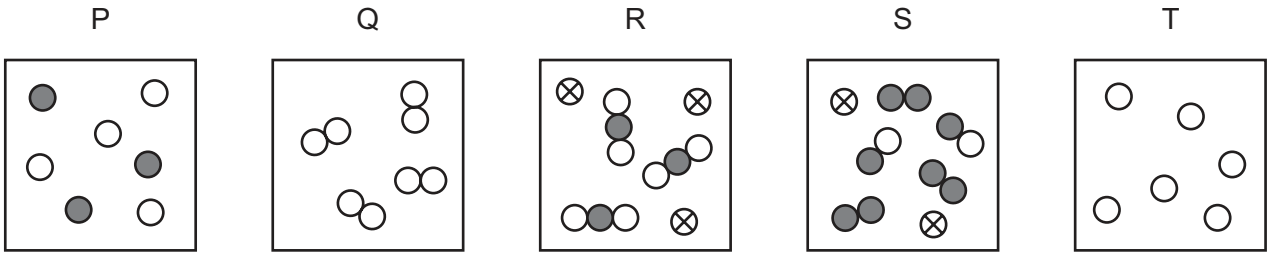

The diagrams represent different substances.

Which row correctly describes the substances?

	only separate atoms	only molecules	mixture of atoms and molecules
A	P	Q	S
B	Q	T	R
C	T	P	R
D	T	Q	P

20 In the electrolysis of molten lead(II) bromide, what is the electrolyte?

A anode

B bromine

C lead

D lead bromide

21 The table shows the initial and final temperatures in a series of experiments.

Which experiment is most exothermic?

	initial temperature / °C	final temperature / °C
A	16.0	24.0
B	18.5	27.0
C	17.5	26.5
D	18.5	14.0

https://xtremepape.rs/

22 Iron(III) oxide, Fe_2O_3, reacts with carbon monoxide, CO, to produce iron and carbon dioxide. The equation for the reaction is

$$Fe_2O_3 + 3CO \rightarrow 2Fe + 3CO_2$$

Which statement is **not** correct?

A Carbon is neither oxidised nor reduced.

B Carbon is oxidised.

C Iron is reduced.

D This is a redox reaction.

23 Which statement about transition metals is **not** correct?

A They are often used as catalysts.

B They form colourless compounds.

C They have high densities.

D They have high melting points.

24 Which statement about Group I elements is correct?

A Their melting points increase down the group.

B They are relatively soft metals.

C They do not react with cold water.

D They include sodium, potassium and calcium.

25 Gasoline is a hydrocarbon fuel obtained from crude oil.

Which statement is correct?

A Gasoline burns to form carbon dioxide and water.

B Gasoline contains the elements carbon, hydrogen and oxygen.

C Gasoline is used as a fuel for diesel engines.

D The combustion of gasoline is an endothermic reaction.

© UCLES 2014

https://xtremepape.rs/

26 Copper can be made from copper oxide by reacting it with carbon at a high temperature.

Why is carbon used?

A It does not react with copper.

B It is a conductor of electricity.

C It is a high melting point solid.

D It is more reactive than copper.

27

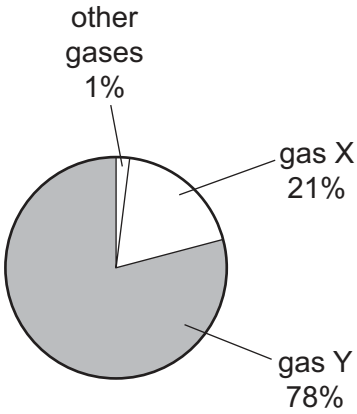

The diagram shows the approximate composition of air.

What are gases X and Y?

	gas X	gas Y
A	carbon dioxide	oxygen
B	nitrogen	oxygen
C	oxygen	carbon dioxide
D	oxygen	nitrogen

https://xtremepape.rs/

28

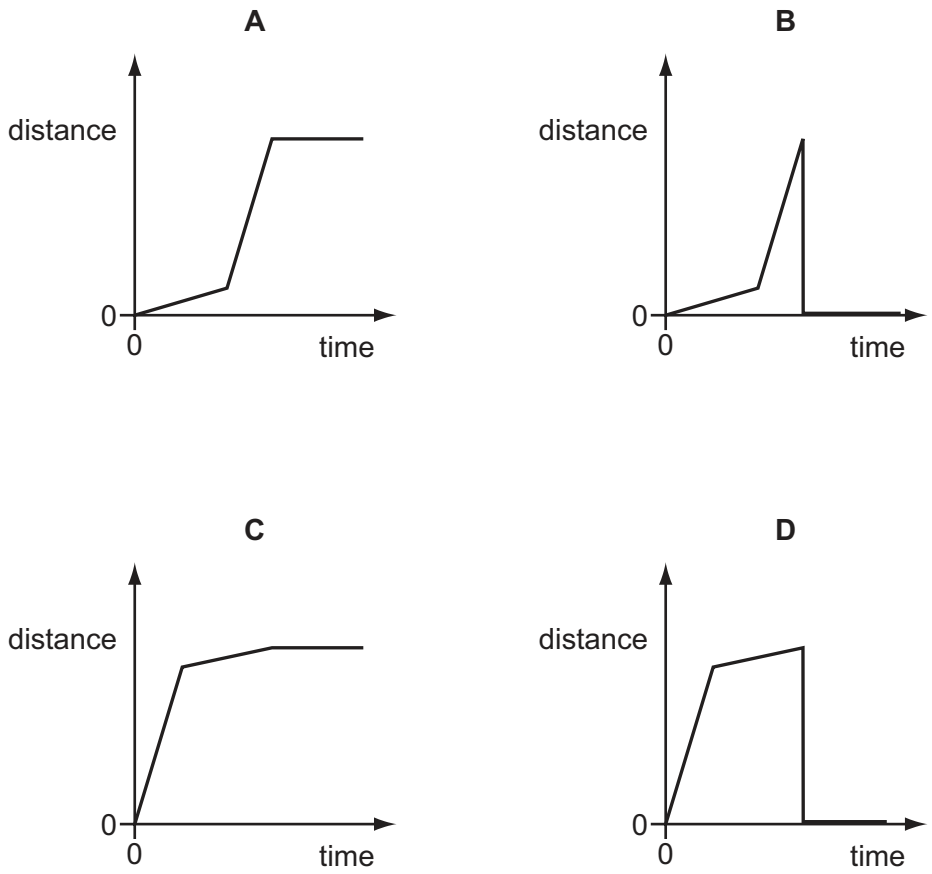

A boy walks along a track. He starts running, and finally stops for a rest.

Which distance / time graph represents his journey?

29 Which line in the table shows the unit for force, the unit for mass and the unit for weight?

	force	mass	weight
A	kg	kg	N
B	kg	N	kg
C	N	kg	N
D	N	N	kg

https://xtremepape.rs/

30

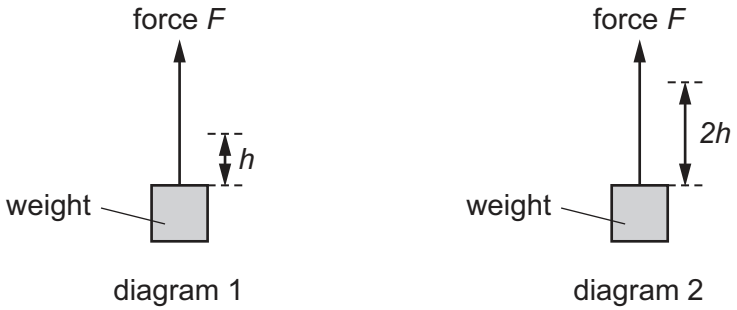

Diagram 2 shows the same force *F* lifting the same weight through a height 2*h*.

In both diagrams, air resistance and friction are negligible.

Diagram 1 shows a force *F* lifting a weight through a height *h*.

Each lift can take either 1 s or 10 s.

Which row shows the greatest power being developed when the weight is lifted?

	total height lifted	time taken for the lift / s
A	*h*	1
B	*h*	10
C	2*h*	1
D	2*h*	10

31 A liquid evaporates when molecules leave its surface.

Which molecules leave the surface, and what happens to the temperature of the remaining liquid?

A The more energetic molecules leave and the temperature falls.

B The more energetic molecules leave and the temperature rises.

C The less energetic molecules leave and the temperature falls.

D The less energetic molecules leave and the temperature rises.

https://xtremepape.rs/

32

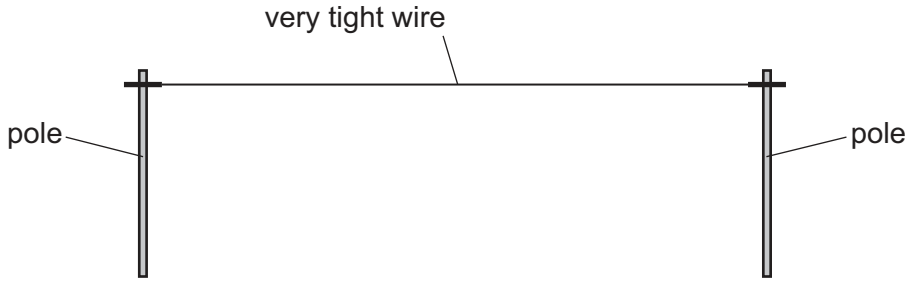

A telephone engineer connects a wire between two poles on a very hot day in a desert. He makes the wire very tight.

During the night, it becomes very cold.

What could happen to the wire, and why?

	what could happen	why
A	it breaks	it contracts
B	it breaks	it expands
C	it sags lower down	it contracts
D	it sags lower down	it expands

33

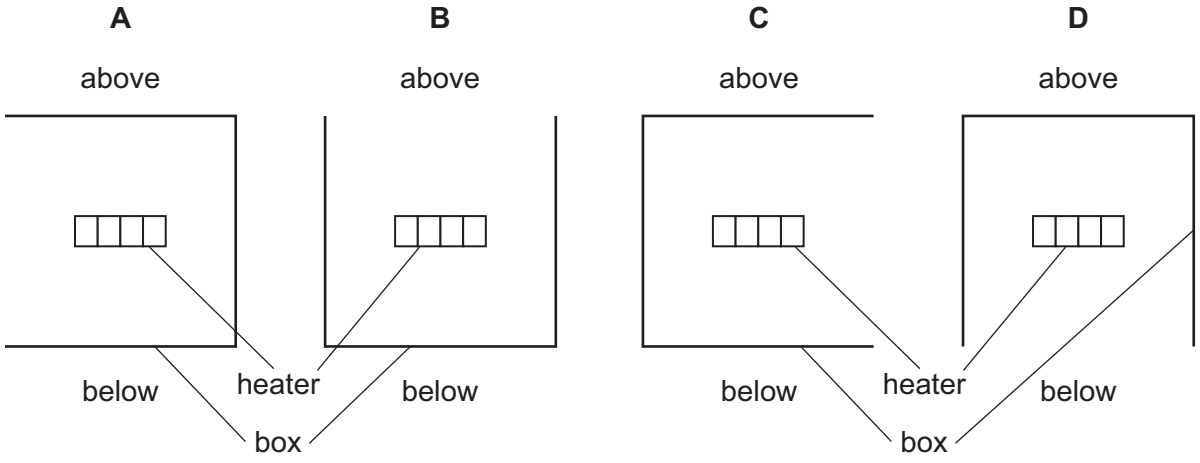

An electric heater is placed inside a metal box which has one side open. The diagram shows four possible positions of the box.

The heater is switched on for several minutes.

In which position does the box become the hottest?

https://xtremepape.rs/

34

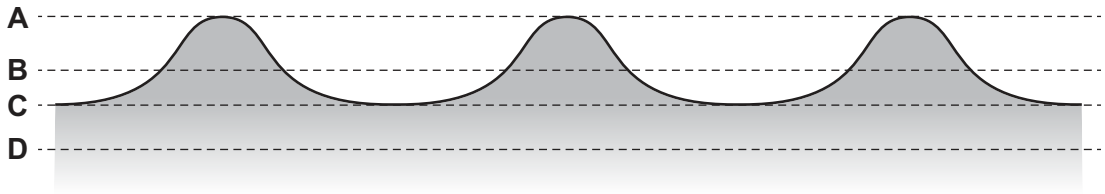

The diagram shows a section through waves on water.

Which dotted line shows the position of the water surface before the wave reaches it?

35 A plane mirror is on a wall.

Which description of the image formed by the mirror is correct?

A upright and smaller than the object

B upright and the same size as the object

C inverted and smaller than the object

D inverted and the same size as the object

36 Which electromagnetic waves have the smallest wavelength and which electromagnetic waves have the highest frequency?

	shortest wavelength	highest frequency
A	radio waves	gamma rays
B	microwaves	microwaves
C	gamma rays	gamma rays
D	microwaves	radio waves

37 The sound from a drum is loud and has a low pitch.

Which row describes the amplitude and the frequency of the sound?

	amplitude	frequency
A	large	high
B	large	low
C	small	high
D	small	low

https://xtremepape.rs/

38 When a plastic rod is rubbed with a cloth, the rod becomes positively charged.

How is this explained?

A Electrons have been added to the rod.

B Electrons have been removed from the rod.

C Neutrons have been added to the rod.

D Neutrons have been removed from the rod.

39 Why is a fuse used in an electric circuit in a house?

A to increase the resistance of the circuit

B to keep the power used at a constant value

C to prevent a short circuit from occurring

D to stop the cables overheating

40 Two resistors of resistance 6.0 ohms and 3.0 ohms are combined first in series and then in parallel.

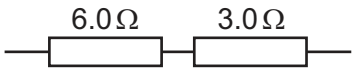

arrangement 1

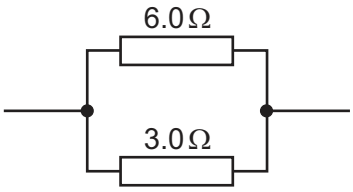

arrangement 2

Which row shows the resistance of arrangement 1 and the resistance of arrangement 2?

	resistance of arrangement 1	resistance of arrangement 2
A	9 Ω	2 Ω
B	9 Ω	9 Ω
C	18 Ω	2 Ω
D	18 Ω	9 Ω

https://xtremepape.rs/

BLANK PAGE

https://xtremepape.rs/

BLANK PAGE

https://xtremepape.rs/

BLANK PAGE

https://xtremepape.rs/

DATA SHEET
The Periodic Table of the Elements

Group I	Group II											Group III	Group IV	Group V	Group VI	Group VII	Group 0
							1 **H** Hydrogen 1										4 **He** Helium 2
7 **Li** Lithium 3	9 **Be** Beryllium 4											11 **B** Boron 5	12 **C** Carbon 6	14 **N** Nitrogen 7	16 **O** Oxygen 8	19 **F** Fluorine 9	20 **Ne** Neon 10
23 **Na** Sodium 11	24 **Mg** Magnesium 12											27 **Al** Aluminium 13	28 **Si** Silicon 14	31 **P** Phosphorus 15	32 **S** Sulfur 16	35.5 **Cl** Chlorine 17	40 **Ar** Argon 18
39 **K** Potassium 19	40 **Ca** Calcium 20	45 **Sc** Scandium 21	48 **Ti** Titanium 22	51 **V** Vanadium 23	52 **Cr** Chromium 24	55 **Mn** Manganese 25	56 **Fe** Iron 26	59 **Co** Cobalt 27	59 **Ni** Nickel 28	64 **Cu** Copper 29	65 **Zn** Zinc 30	70 **Ga** Gallium 31	73 **Ge** Germanium 32	75 **As** Arsenic 33	79 **Se** Selenium 34	80 **Br** Bromine 35	84 **Kr** Krypton 36
85 **Rb** Rubidium 37	88 **Sr** Strontium 38	89 **Y** Yttrium 39	91 **Zr** Zirconium 40	93 **Nb** Niobium 41	96 **Mo** Molybdenum 42	**Tc** Technetium 43	101 **Ru** Ruthenium 44	103 **Rh** Rhodium 45	106 **Pd** Palladium 46	108 **Ag** Silver 47	112 **Cd** Cadmium 48	115 **In** Indium 49	119 **Sn** Tin 50	122 **Sb** Antimony 51	128 **Te** Tellurium 52	127 **I** Iodine 53	131 **Xe** Xenon 54
133 **Cs** Caesium 55	137 **Ba** Barium 56	139 **La** Lanthanum 57 *	178 **Hf** Hafnium 72	181 **Ta** Tantalum 73	184 **W** Tungsten 74	186 **Re** Rhenium 75	190 **Os** Osmium 76	192 **Ir** Iridium 77	195 **Pt** Platinum 78	197 **Au** Gold 79	201 **Hg** Mercury 80	204 **Tl** Thallium 81	207 **Pb** Lead 82	209 **Bi** Bismuth 83	**Po** Polonium 84	**At** Astatine 85	**Rn** Radon 86
Fr Francium 87	226 **Ra** Radium 88	227 **Ac** Actinium 89 †															

140 **Ce** Cerium 58	141 **Pr** Praseodymium 59	144 **Nd** Neodymium 60	**Pm** Promethium 61	150 **Sm** Samarium 62	152 **Eu** Europium 63	157 **Gd** Gadolinium 64	159 **Tb** Terbium 65	162 **Dy** Dysprosium 66	165 **Ho** Holmium 67	167 **Er** Erbium 68	169 **Tm** Thulium 69	173 **Yb** Ytterbium 70	175 **Lu** Lutetium 71
232 **Th** Thorium 90	**Pa** Protactinium 91	238 **U** Uranium 92	**Np** Neptunium 93	**Pu** Plutonium 94	**Am** Americium 95	**Cm** Curium 96	**Bk** Berkelium 97	**Cf** Californium 98	**Es** Einsteinium 99	**Fm** Fermium 100	**Md** Mendelevium 101	**No** Nobelium 102	**Lr** Lawrencium 103

*58-71 Lanthanoid series
†90-103 Actinoid series

Key

a
X
b

a = relative atomic mass
X = atomic symbol
b = proton (atomic) number

The volume of one mole of any gas is 24 dm^3 at room temperature and pressure (r.t.p.).

Permission to reproduce items where third-party owned material protected by copyright is included has been sought and cleared where possible. Every reasonable effort has been made by the publisher (UCLES) to trace copyright holders, but if any items requiring clearance have unwittingly been included, the publisher will be pleased to make amends at the earliest possible opportunity.

Cambridge International Examinations is part of the Cambridge Assessment Group. Cambridge Assessment is the brand name of University of Cambridge Local Examinations Syndicate (UCLES), which is itself a department of the University of Cambridge.

© UCLES 2014

https://xtremepape.rs/